WS 1 #2

NAME_____

PERIOD_____ DATE_____

GRAPHS OF SOME BASIC FUNCTIONS

1)

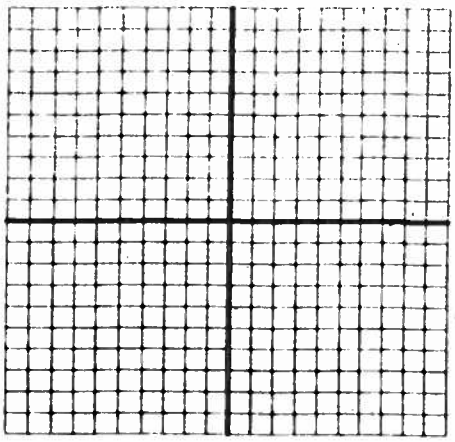

$y = x$

2)

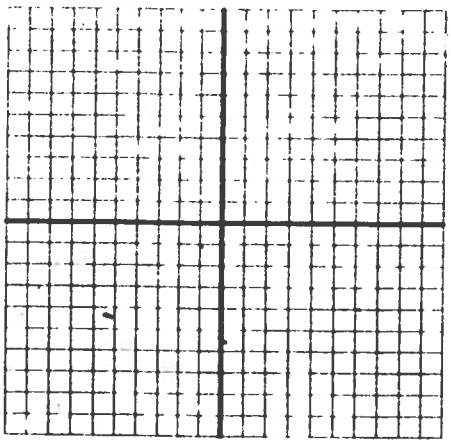

$y = |x|$

3)

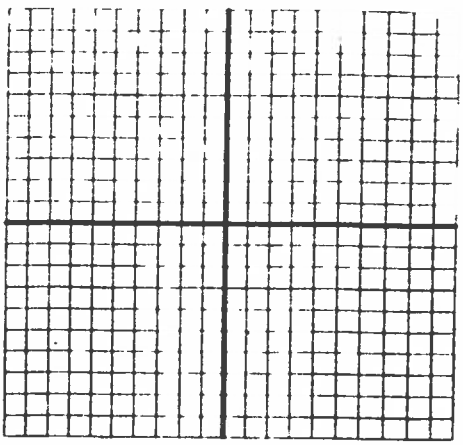

$x = |y|$

4)

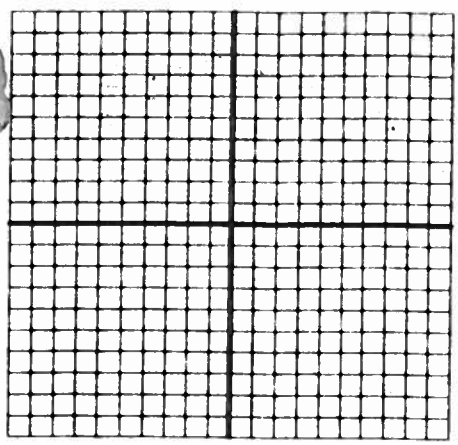

$y = \sqrt{x}$

5)

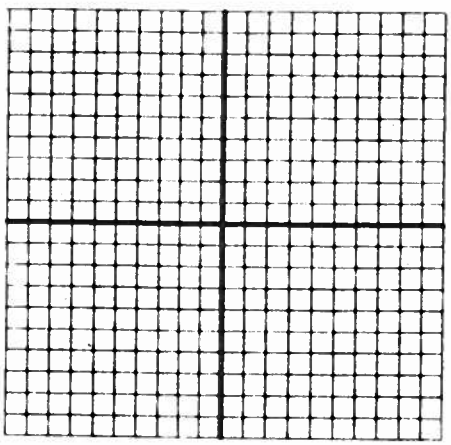

$y = x^2$

6)

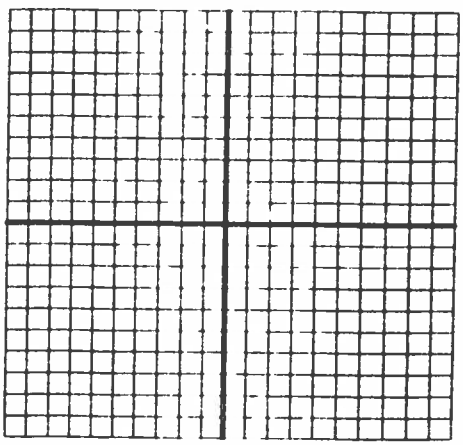

$x = y^2$

7)

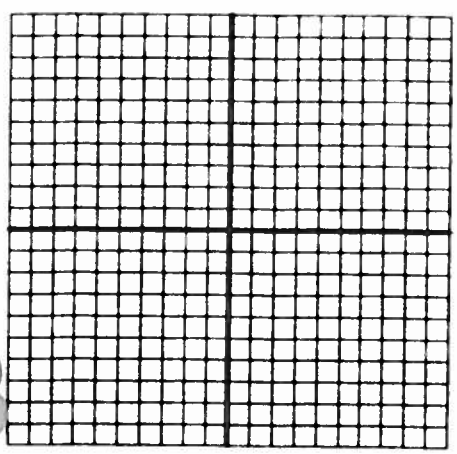

$y = x^3$

8)

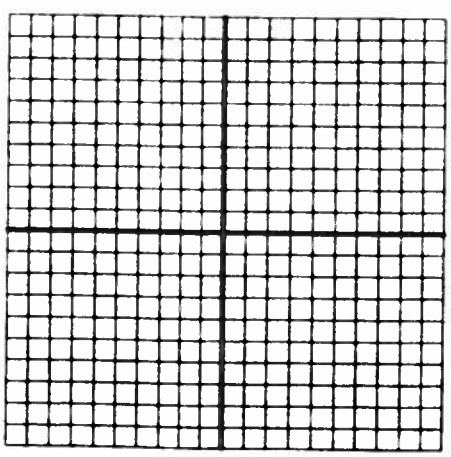

$y = \sqrt[3]{x}$

9)

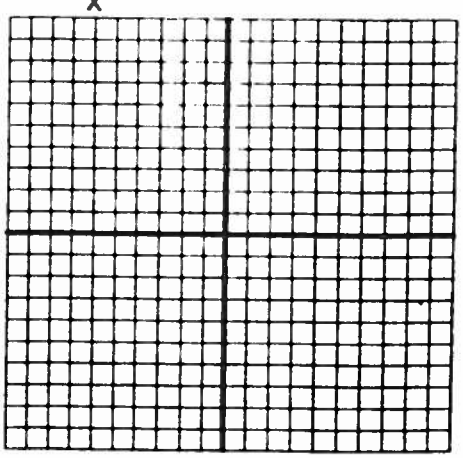

$y = \frac{1}{x}$